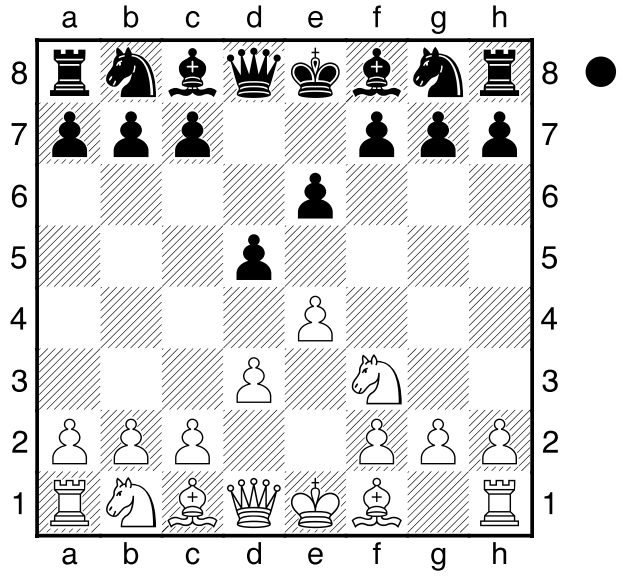

Diagramme

Playchess 1 22/04/09
[,Yves]

Que doivent jouer les noirs ?

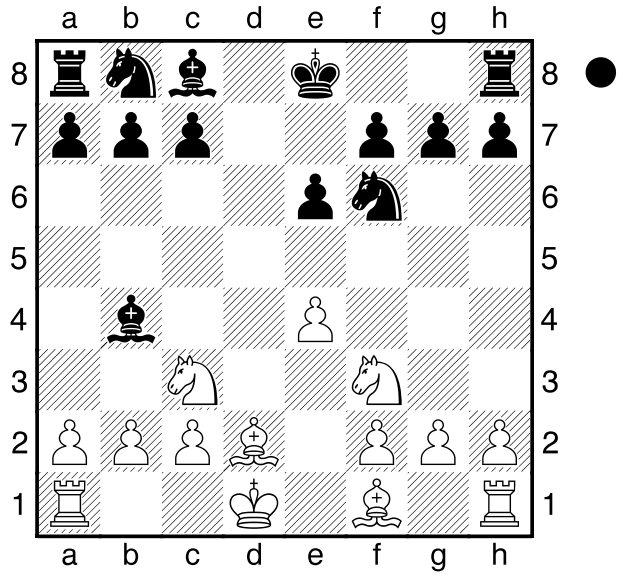

Diagramme

Playchess 2 22/04/09
[,Yves]

Que doivent jouer les noirs ?

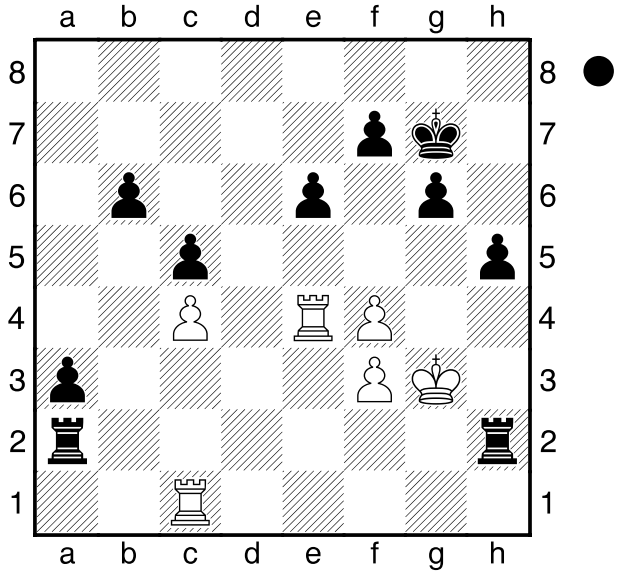

Diagramme

Playchess 3 22/04/09
[,Yves]

Que doivent jouer les noirs ?

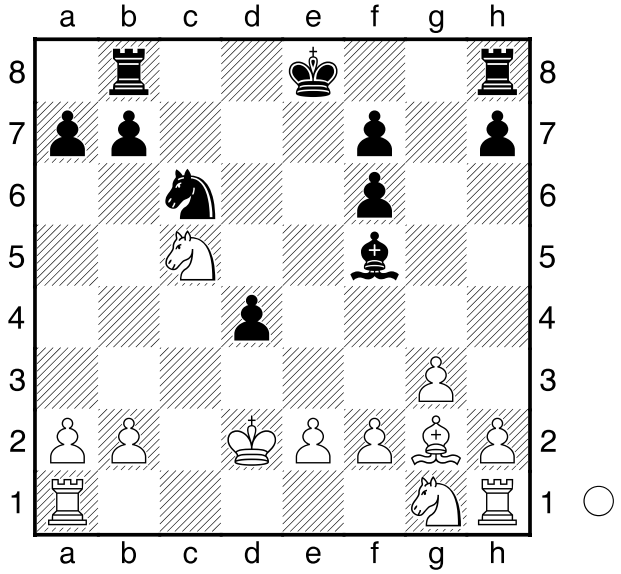

Diagramme

Playchess 4 22/04/09
[,Yves]

Que pensez-vous de 1) Cxb7 ?

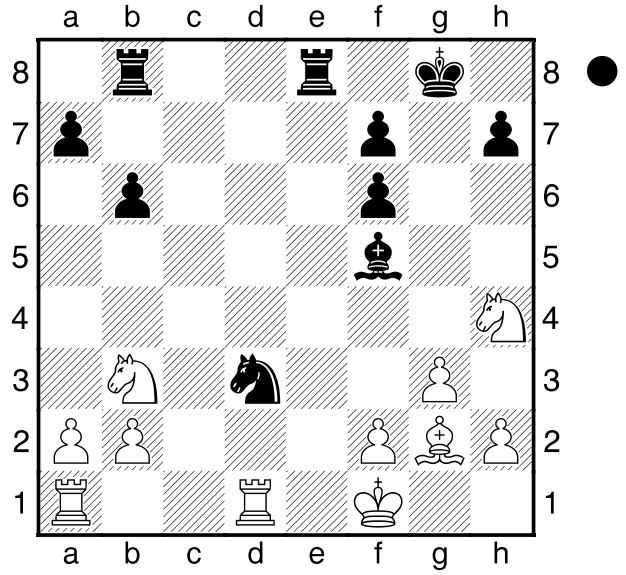

Diagramme

Playchess 5 22/04/09
[,Yves]

Les noirs peuvent-ils prendre le pion b2 ?

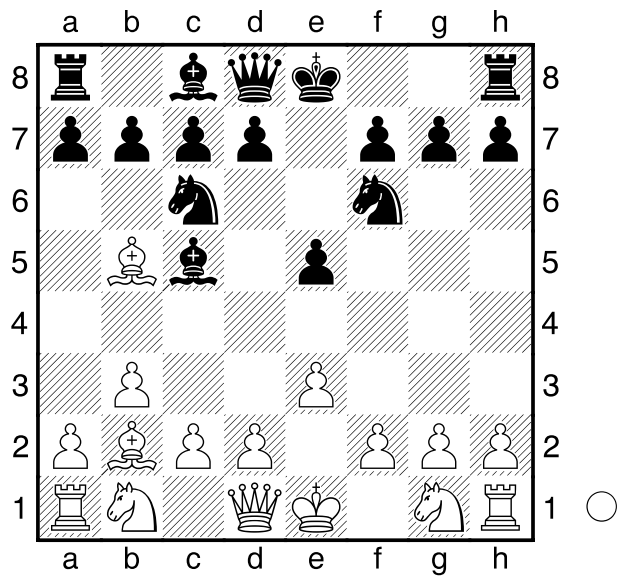

(Diagramme)

Que doivent jouer les blancs ?

Playchess 6 22/04/09
[,Yves]

Diagramme

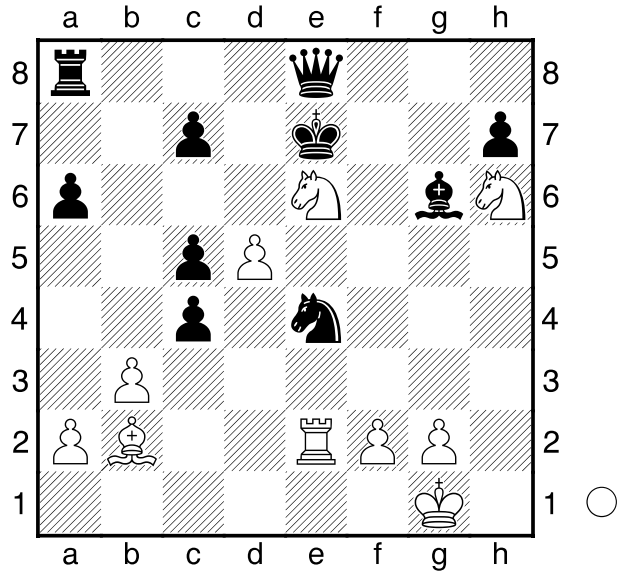

Diagramme

Playchess 7 22/04/09
[,Yves]

Que doivent jouer les blancs ?

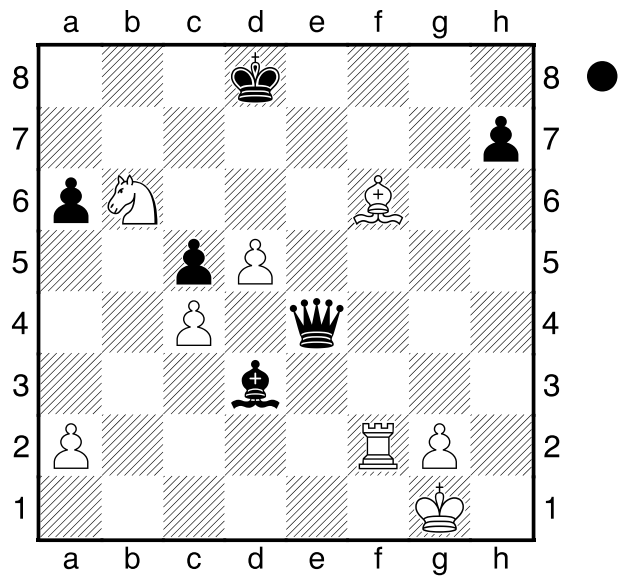

Diagramme

Que doivent jouer les noirs ?

Playchess 8 22/04/09
[,Yves]

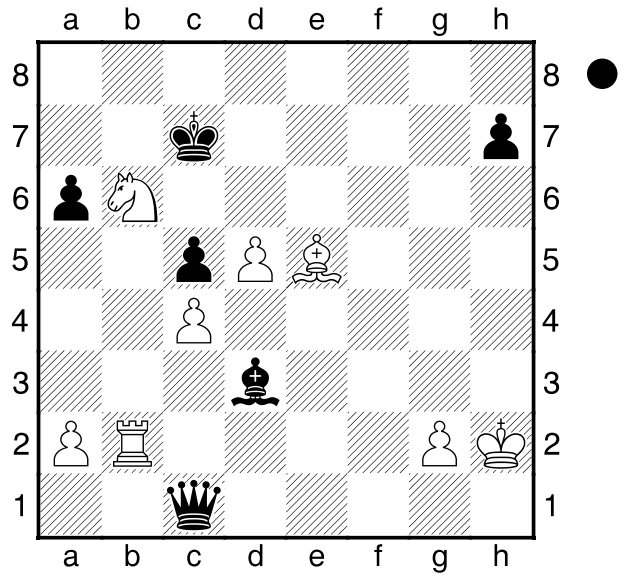

Diagramme

Playchess 9 22/04/09
[,Yves]

Que doivent jouer les noirs ?

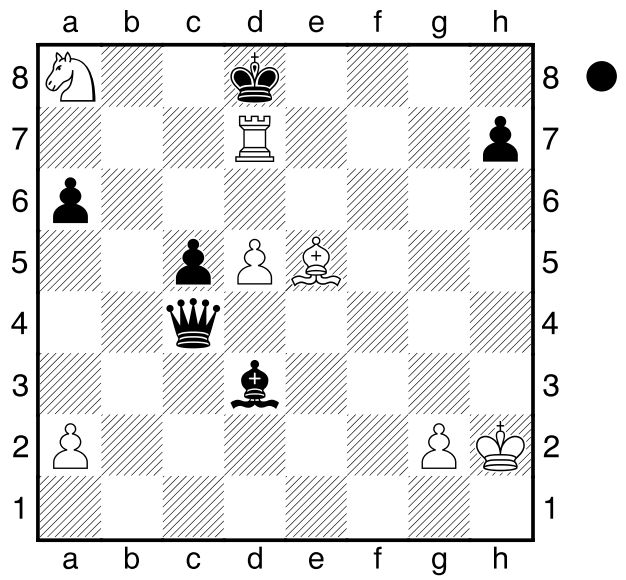

Diagramme

Les noirs peuvent-ils prendre la tour ?

Playchess 10 22/04/09
[,Yves]

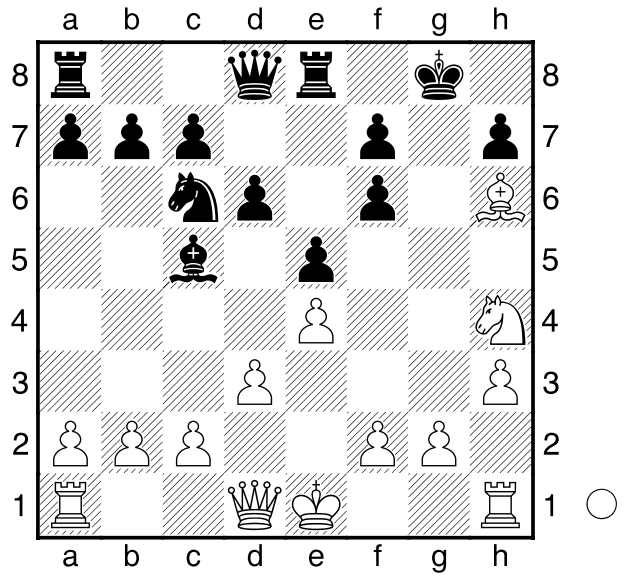

Diagramme

Playchess 11 22/04/09
[,Yves]

Que doivent jouer les blancs ?

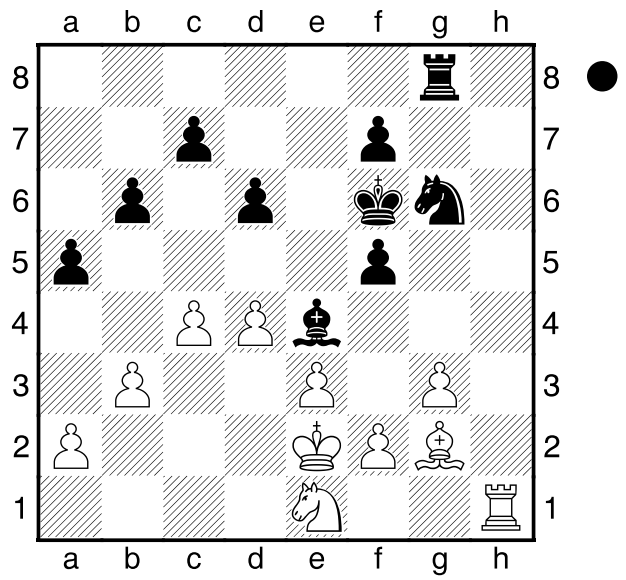

Diagramme

Que doivent jouer les noirs ?

Playchess 12 22/04/09
[,Yves]

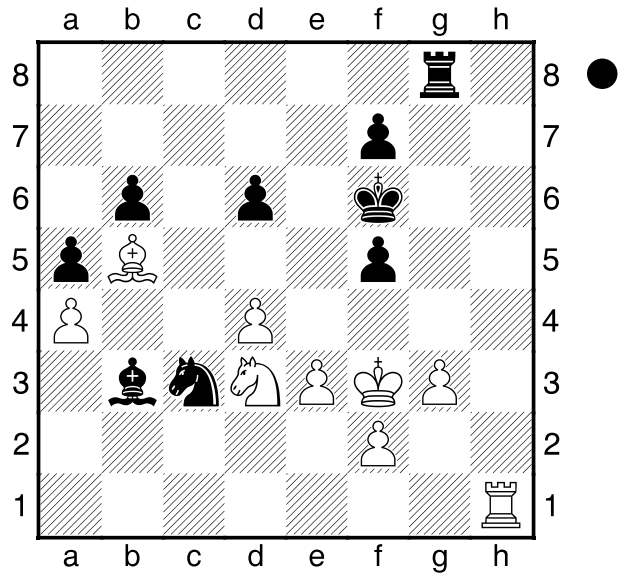

Diagramme

Playchess 13 22/04/09
[,Yves]

Que doivent jouer les noirs ?