MATH

mouton
2

.....

Colorie le mouton demandé

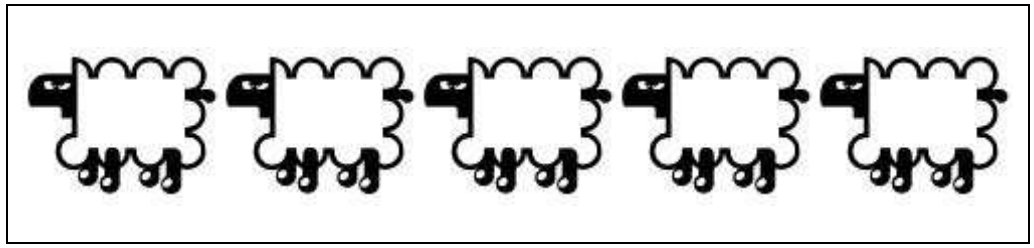

Le deuxième

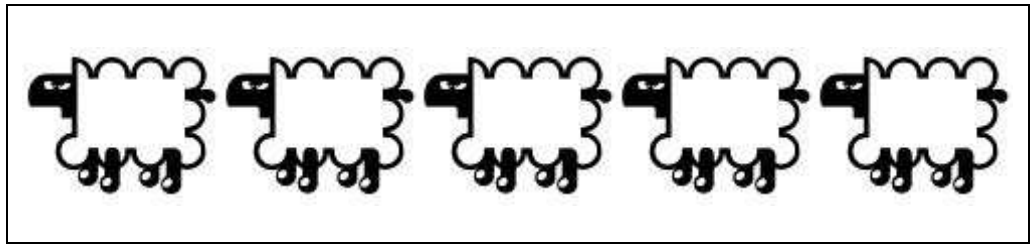

Le quatrième

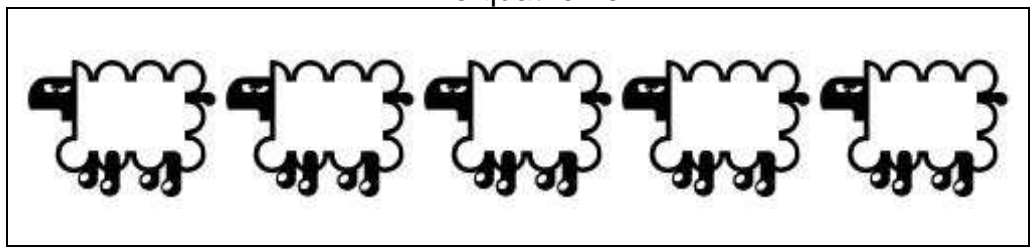

Le dernier

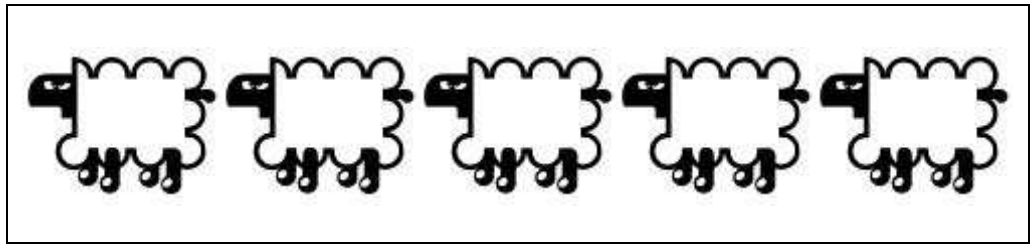

Le premier

1 2 3 4 5 6 7 8 9 10

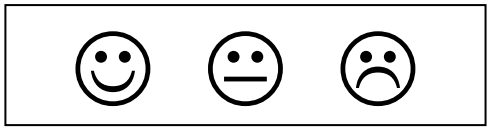

Est-ce que chaque brebis a un agneau

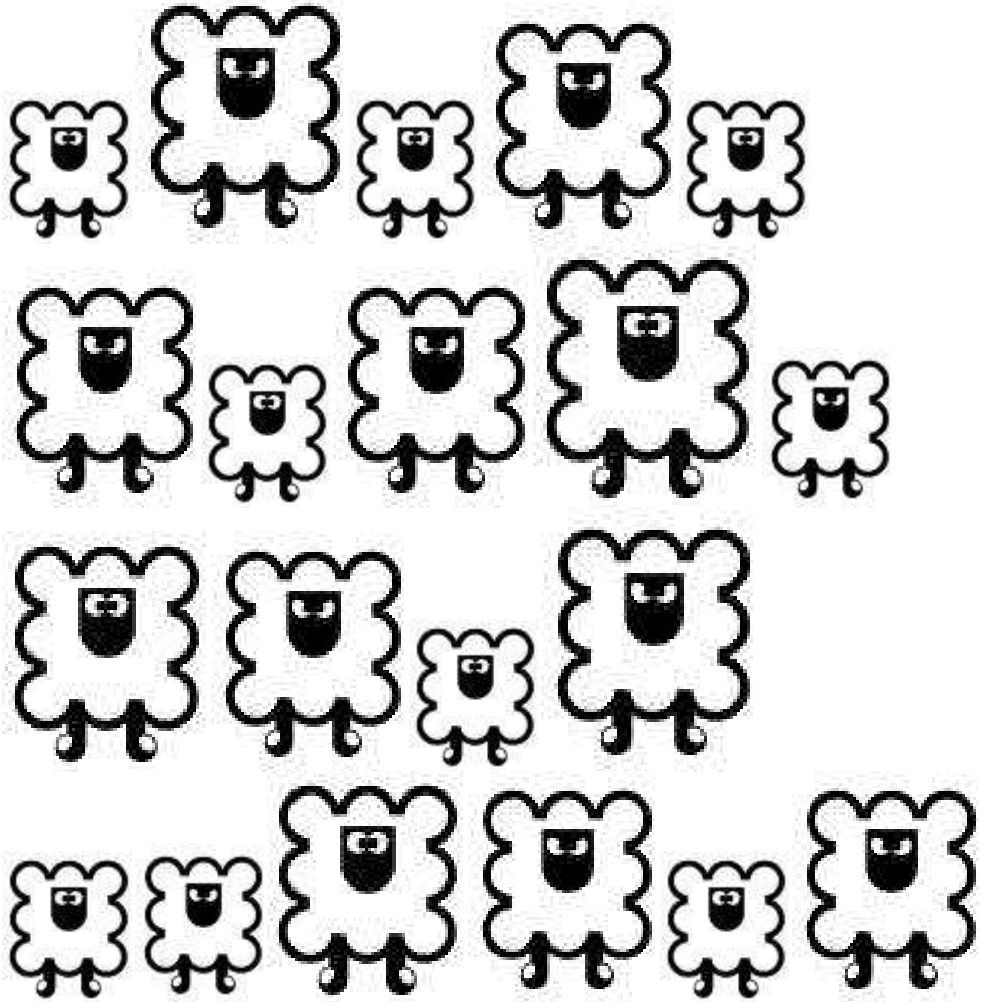

Combien manque-t-il d'agneaux ?

☺ 😐 ☹

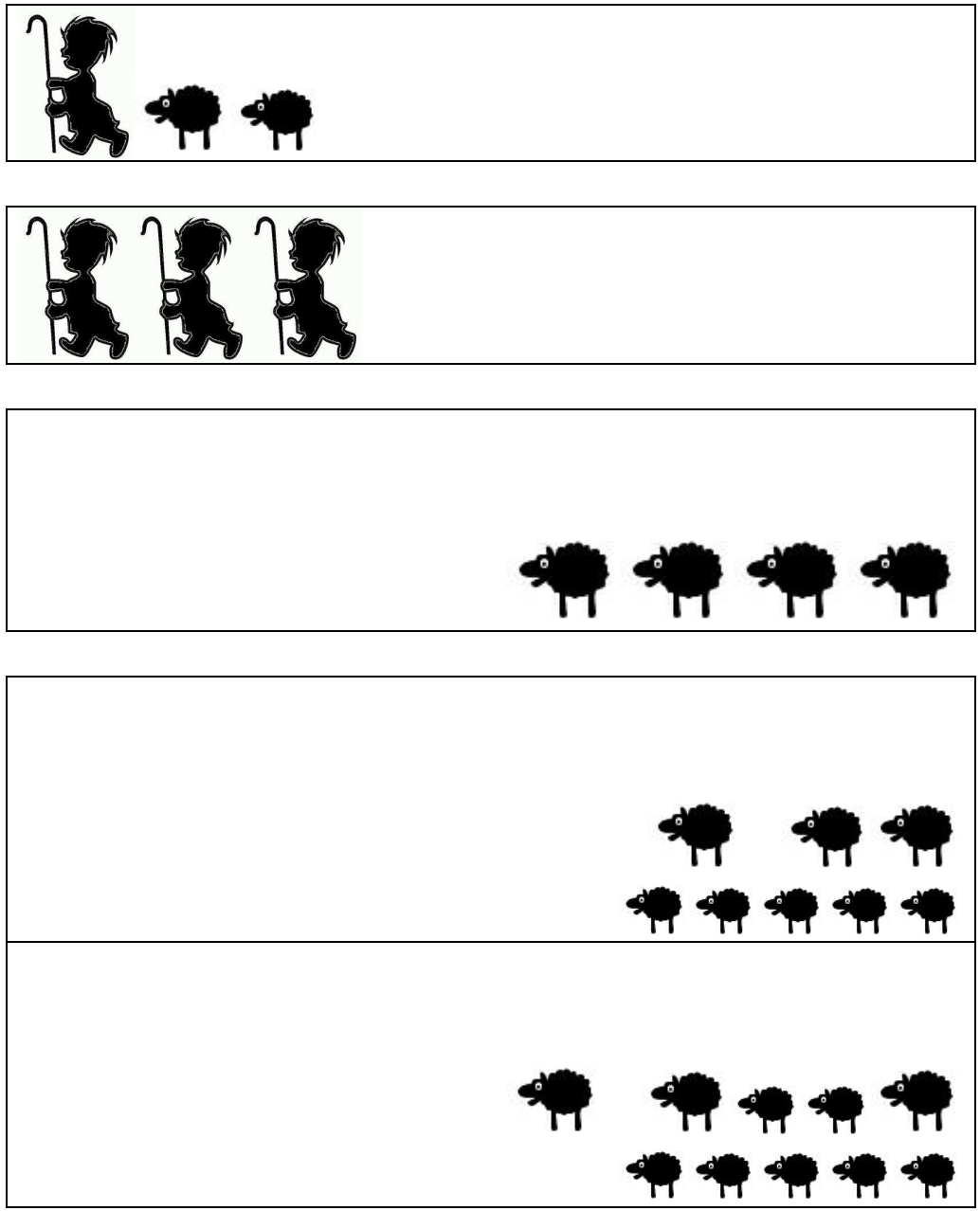

$Chaque berger a deux moutons.

☺ 😐 ☹

Dans quelle case se trouve chaque mouton ?

	A	B	C	D
1				
2				
3				
4				

£ colle les moutons dans la case qui convient

A,2	C,3
D,1	B,4

	A	B	C	D
1				
2				
3				
4				

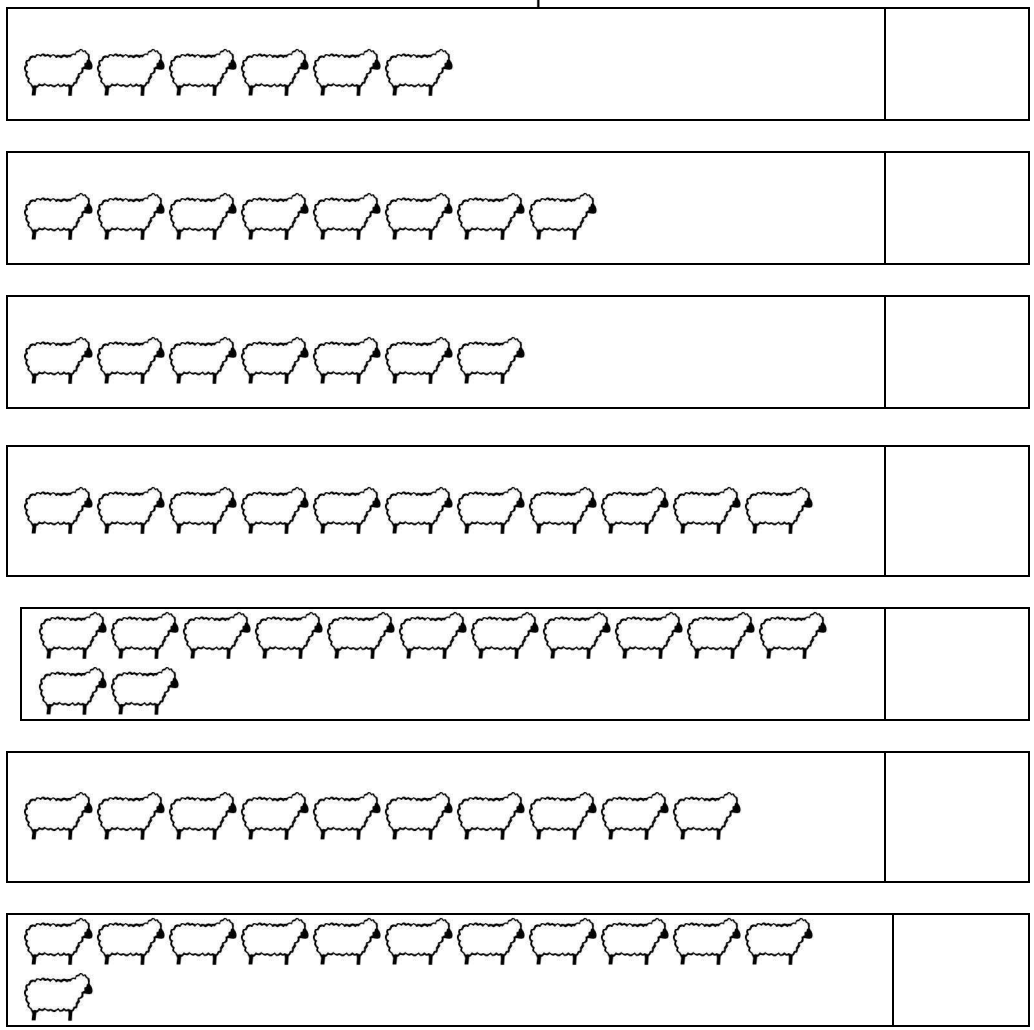

Compte

1 2 3 4 5 6 7 8 9 10 11 12 13

☺ 😐 ☹

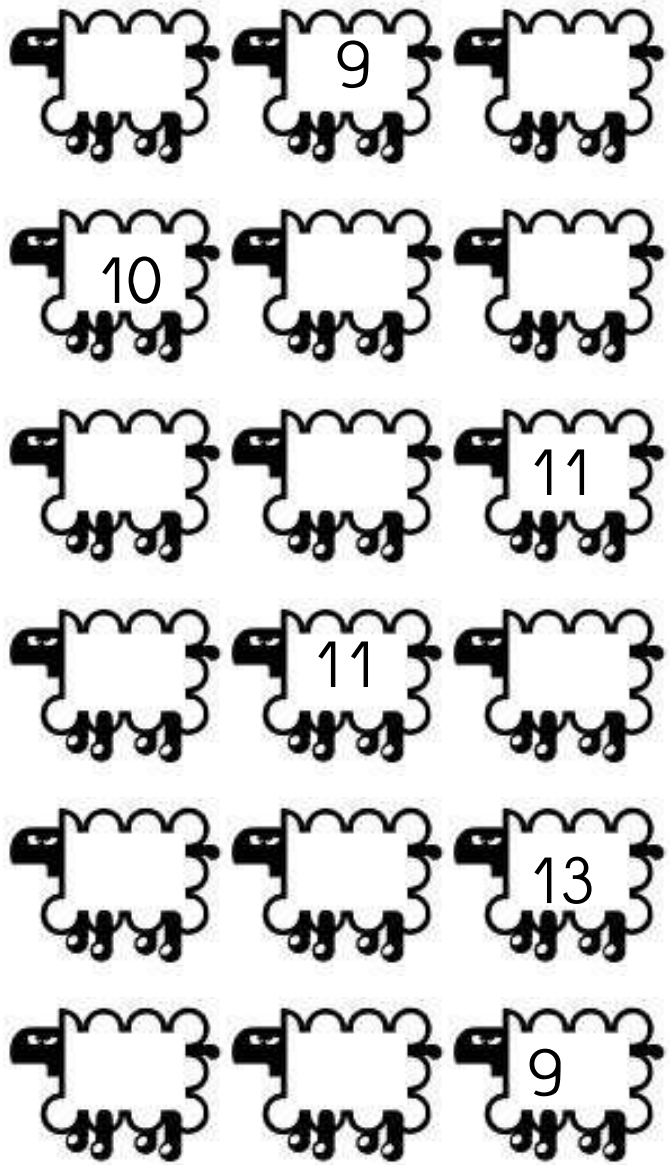

complète

☺ 😐 ☹

Colorie de la même couleur les prés où il y a le même nombre de mouton

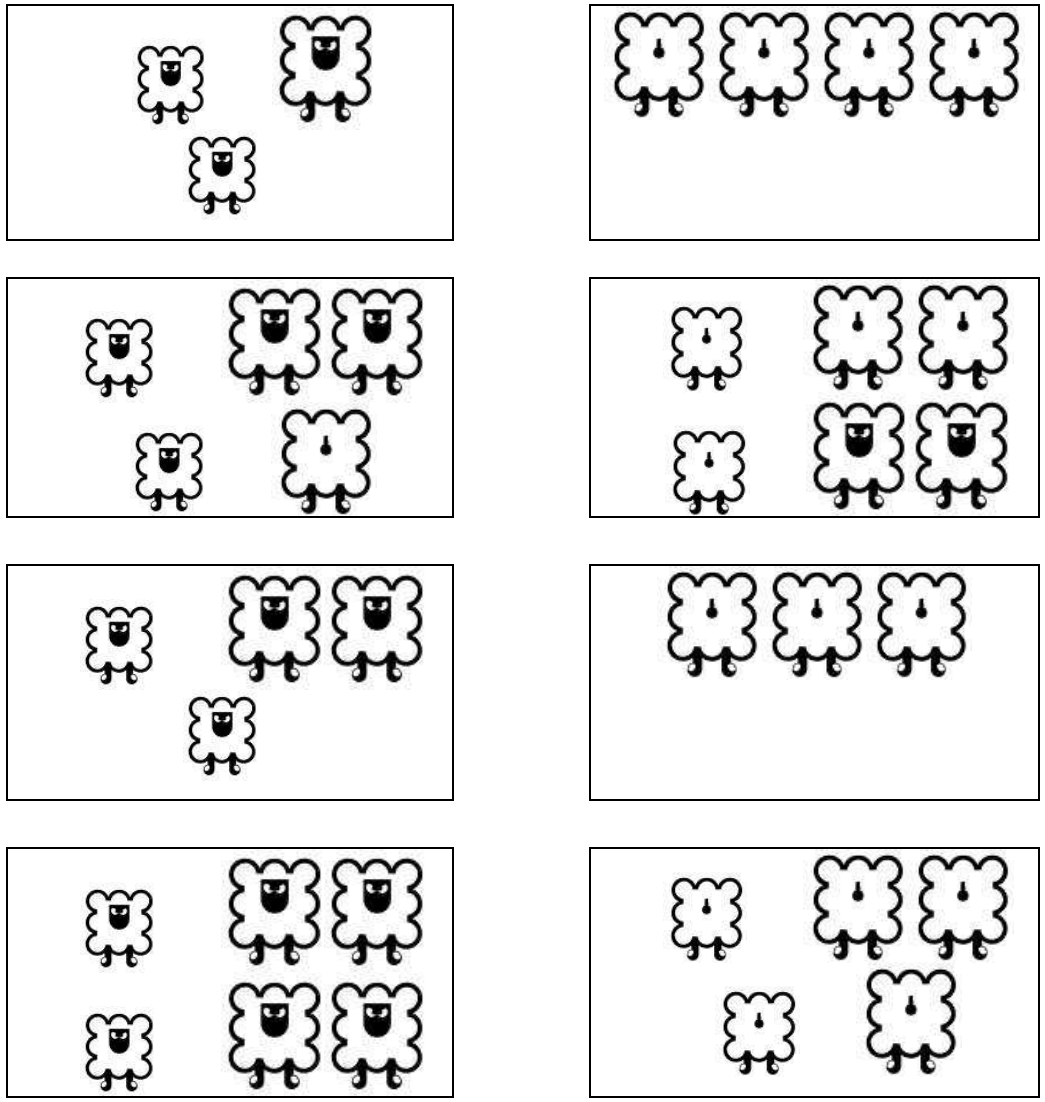

Colorie le mouton placé au dessus d'un mouton noir

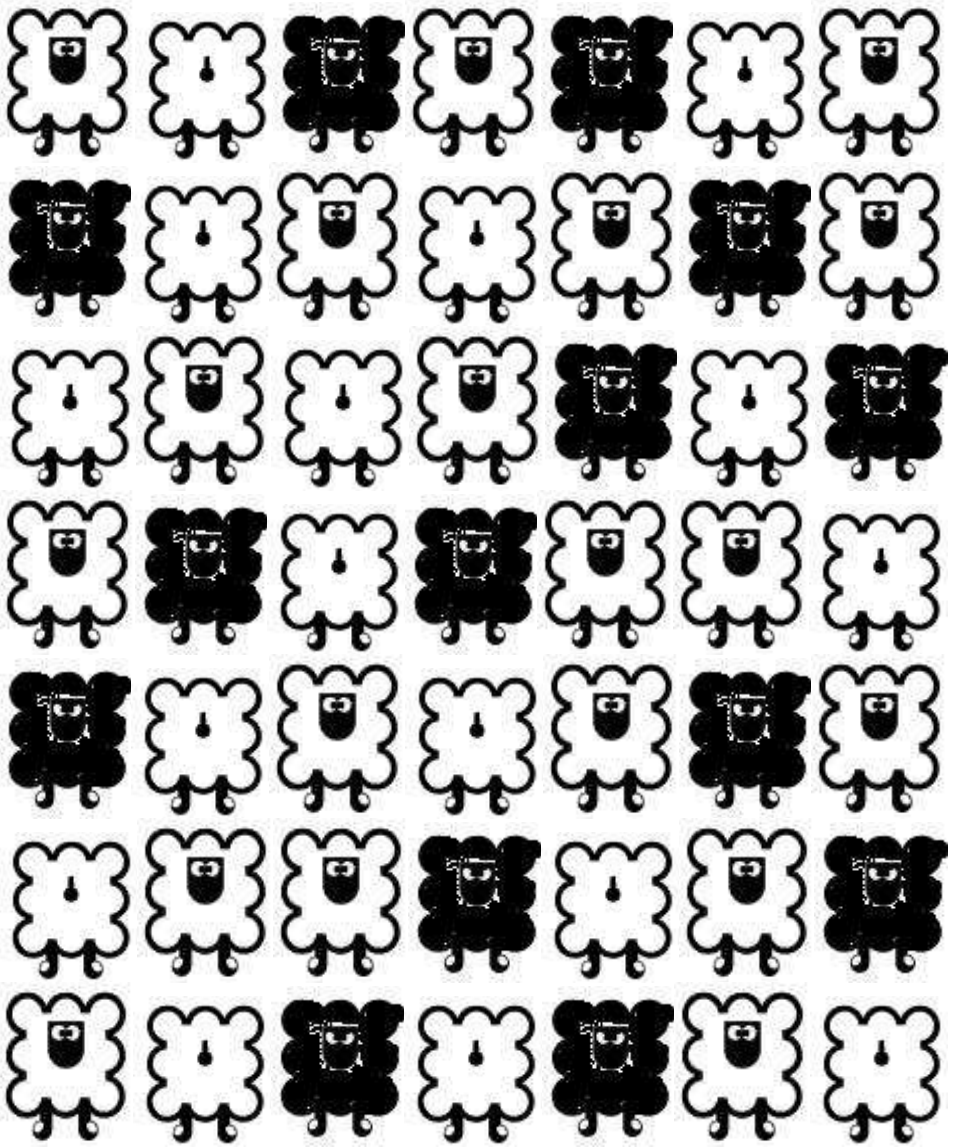

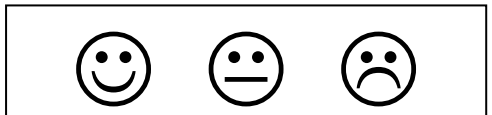

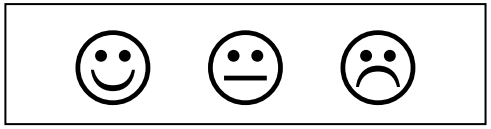

Corrige

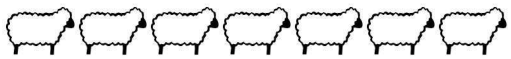	10
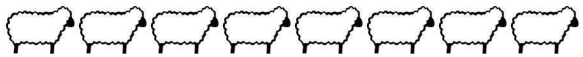	11
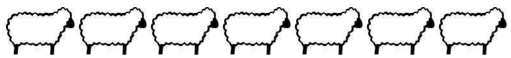	9
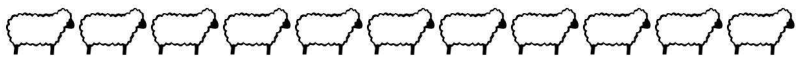	10
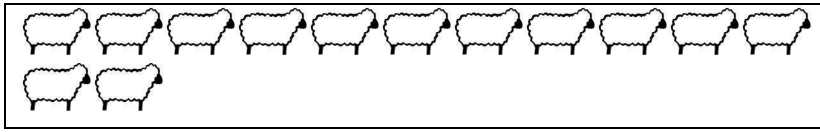	10
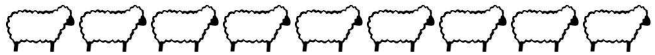	10
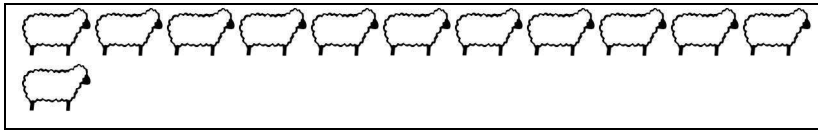	11
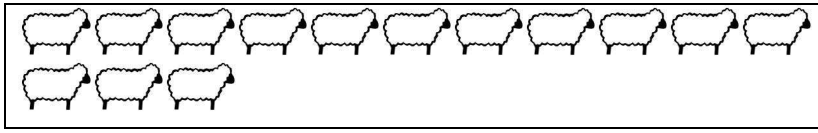	12

1 2 3 4 5 6 7 8 9 10 11 12 13

☺ 😐 ☹

☺ 😐 ☹

$

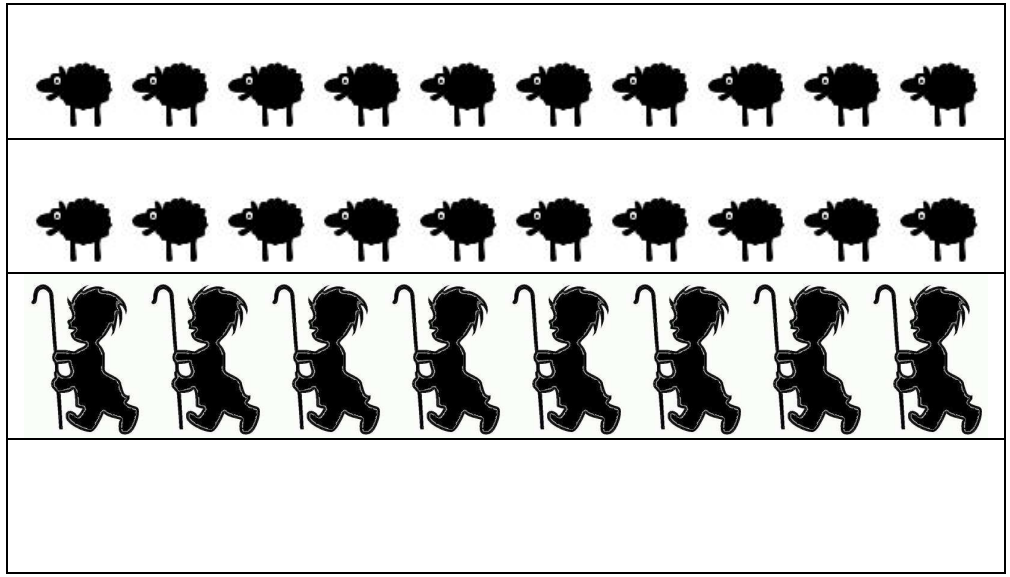

£

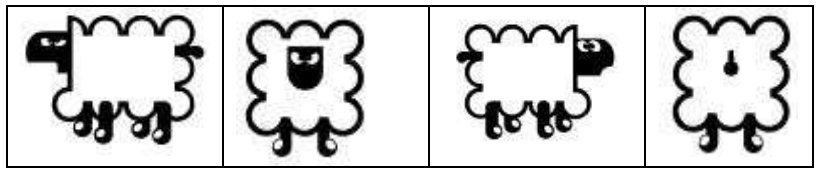